Summer 2019 Paper 3 Q27

1

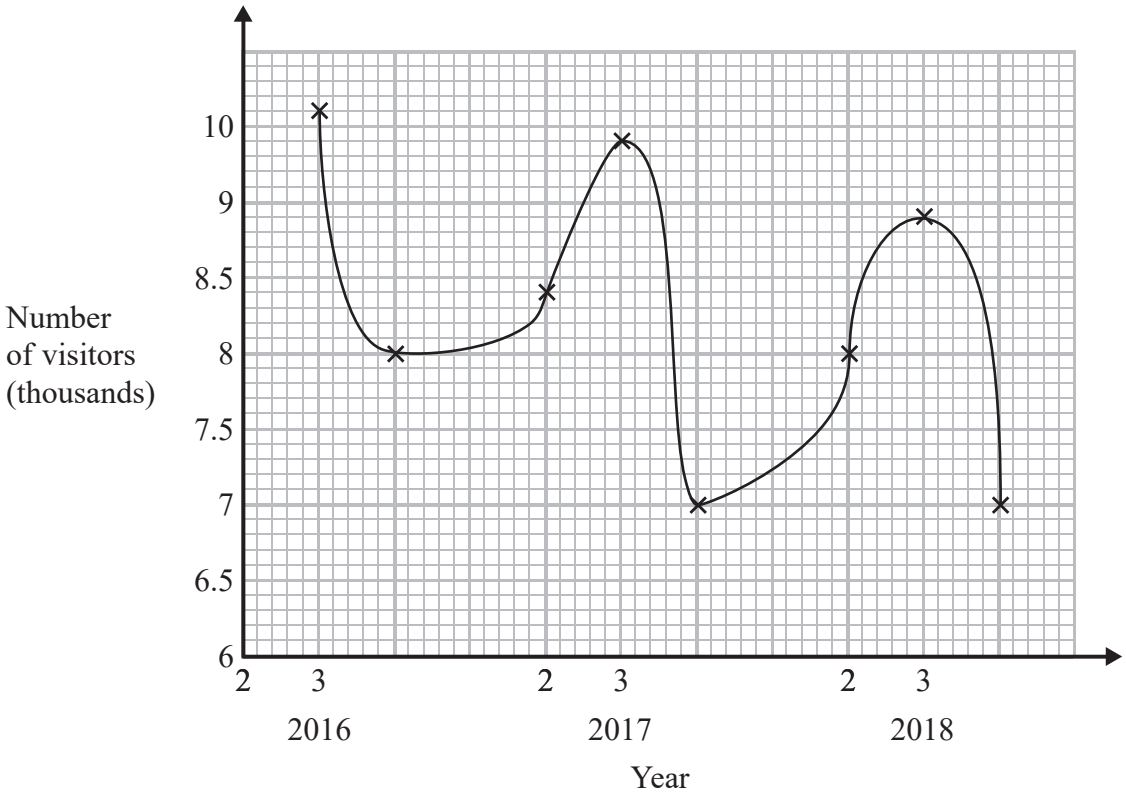

Sean has drawn a time series graph to show the numbers, in thousands, of visitors to a fun park.

Write down two things that are wrong or could be misleading with this graph.

1 .....

.....

.....

2 .....

.....

.....

(Total for Question 1 is 2 marks)

Autumn 2022 Paper 3 Q6

2

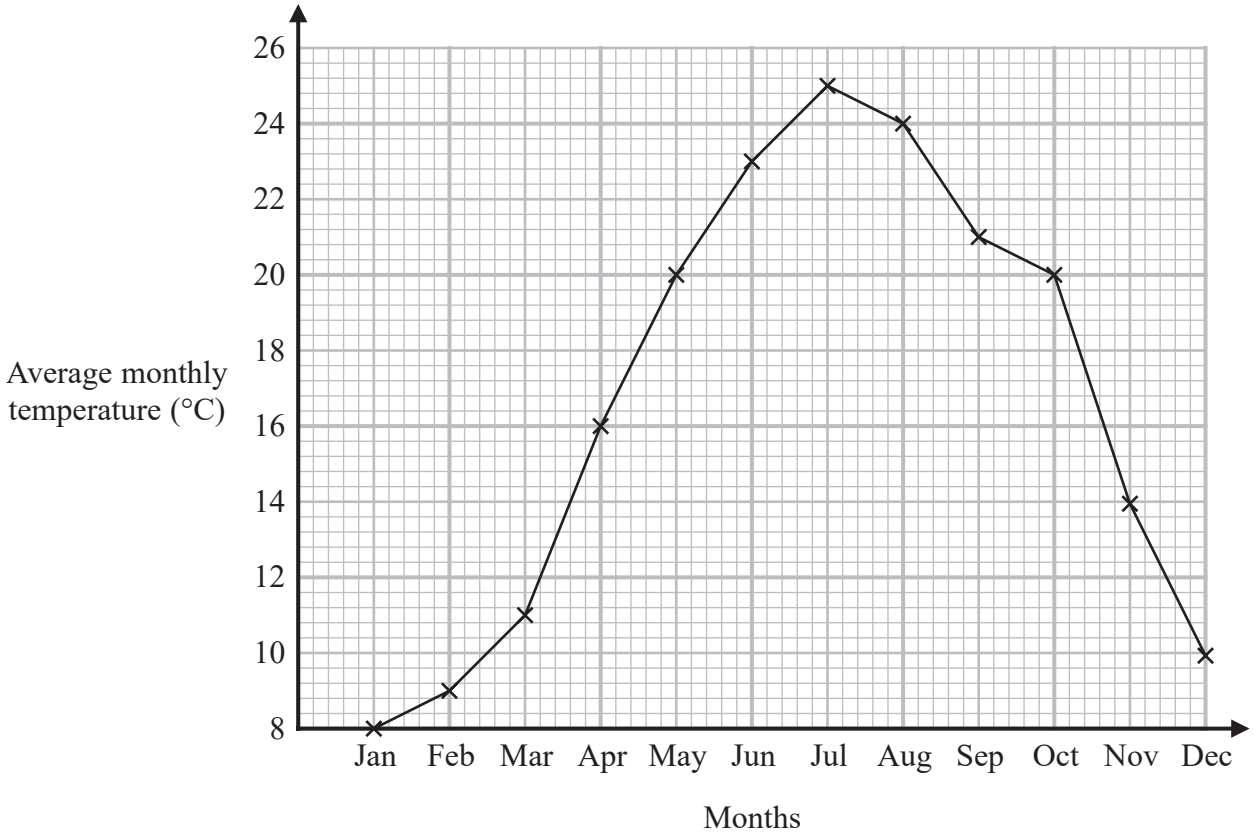

The graph shows information about the average monthly temperature, in °C, in Amman.

(a) For how many months was the average monthly temperature greater than 16°C?

.....

(1)

(b) Write down the two months that had the same average monthly temperature.

..... and .....

(1)

(Total for Question 2 is 2 marks)

Summer 2022 Paper 2 Q9

3

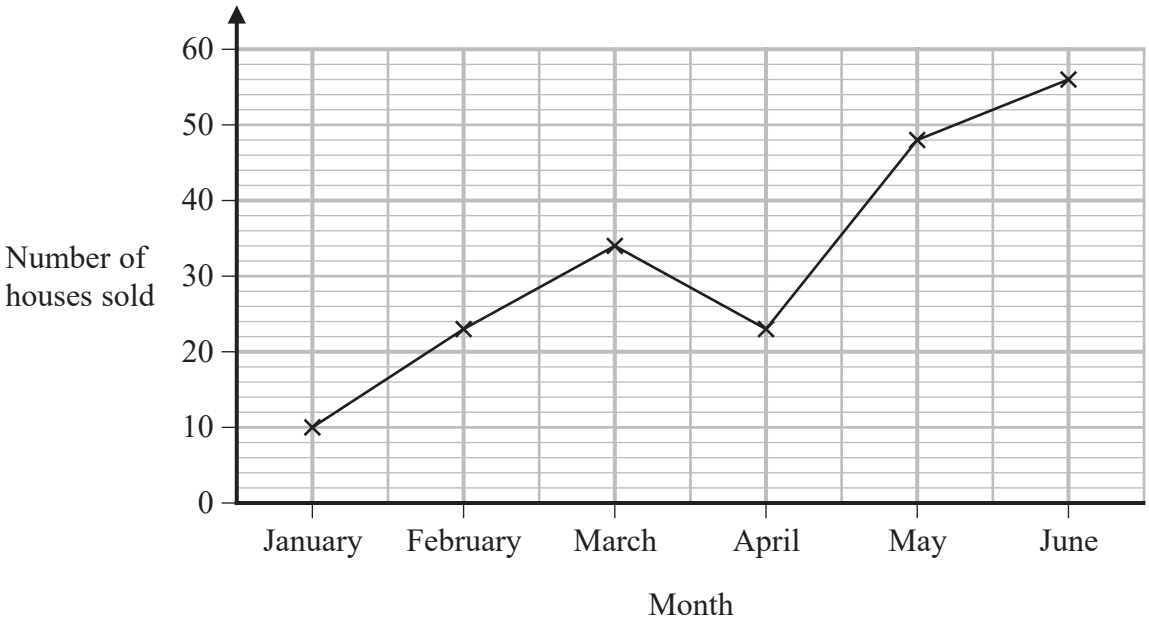

The graph shows information about the number of houses sold by an estate agent in each of six months last year.

(a) How many houses were sold by the estate agent in February?

.....

(1)

(b) For this estate agent, write down the ratio of the number of houses sold in January to the number of houses sold in June.

.....

(2)

(Total for Question 3 is 3 marks)